Buy online

YEAR 3

NAPLAN Sample Questions with Detailed Answers

4 SETS

Language Conventions, Reading, Writing, Numeracy

KILBAHA MULTIMEDIA PUBLISHING PO BOX 2227 KEW VICTORIA 3101 AUSTRALIA	TEL: (03) 9018 5376 FAX: (03) 9817 4334 Email: kilbaha@gmail.com Internet: http://kilbaha.com.au

© Kilbaha Multimedia Publishing
This page must be counted in surveys by Copyright Agency Limited (CAL)
http://copyright.com.au

IMPORTANT COPYRIGHT NOTICE

- This material is copyright. Subject to statutory exception and to the provisions of the relevant collective licensing agreements, no reproduction of any part may take place without the written permission of Kilbaha Pty Ltd.
- The contents of this work are copyrighted. Unauthorised copying of any part of this work is illegal and detrimental to the interests of the author.
- For authorised copying within Australia please check that your institution has a licence from http://www.copyright.com.au/. This permits the copying of small parts of the material, in limited quantities, within the conditions set out in the licence.
- All of these pages must be counted in Copyright Agency Limited (CAL) surveys
- This file must not be uploaded to the Internet.

These suggested answers have no official status.

While every care has been taken, no guarantee is given that these answers are free from error. Please contact us if you believe you have found an error.

CAUTION NEEDED!

All Web Links when created linked to appropriate Web Sites. Teachers and parents must always check links before using them with students to ensure that students are protected from unsuitable Web Content. Kilbaha Multimedia Publishing is not responsible for links that have been changed in this document or links that have been redirected.

Kilbaha Pty Ltd has provided resources for schools and students since 1978. Our Trial Tests, answers and web links have no connection with and are not endorsed by ACARA - The Australian Curriculum, Assessment and Reporting Authority, which is responsible for managing the NAPLAN™ tests.

NATIONAL ASSESSMENT PROGRAM LITERACY AND NUMERACY

LANGUAGE CONVENTIONS

YEAR 3

SAMPLE QUESTIONS

These sample questions illustrate some of the question types and formats which will appear in the 2008 NAPLAN.

Curriculum Corporation gratefully acknowledges the following organisations in contributing sample material to this document:

- The New South Wales Department of Education and Training
- The Western Australian Department of Education and Training
- The South Australian Department of Education and Children's Services
- The Tasmanian Department of Education
- The Australian Capital Territory Department of Education and Training;
- The Northern Territory Department of Employment Education and Training
- The Victorian Curriculum and Assessment Authority
- The Queensland Studies Authority

© 2007 State of New South Wales through the Department of Education and Training
State of Western Australia through the Department of Education and Training
Government of South Australia through the Department of Education and Children's Services
State of Tasmania through the Department of Education
Australian Capital Territory through the Department of Education and Training
Northern Territory Government through the Department of Employment Education and Training
Victorian Curriculum and Assessment Authority
Queensland Studies Authority
Curriculum Corporation on behalf of the Ministerial Council on Education, Employment, Training and Youth Affairs (MCEETYA)

The sample material in this document is copyright the above bodies. You may use it in accordance with the Terms set out in the Copyright Notice.

The spelling mistakes in these sentences have been circled.
Write the correct spelling for each circled word in the box.

1 I love going to (toun) at the weekend. [ ] 1

2 Sally has (grean) eyes. [ ] 2

3 I (knoe) all of my multiplication tables. [ ] 3

4 We (jumpt) on the trampoline. [ ] 4

5 My sister (plaes) the piano well. [ ] 5

Read the text about *Joe and the puppy.*
Each line has one word that is incorrect.
Write the correct spelling of the word in the box.

Joe and the puppy

6 Joe wanted to know whare the [ ] 6

7 littel puppy came from. If it did not [ ] 7

8 belong to anyone, he wannted to [ ] 8

9 taek it home as his pet. [ ] 9

SAMPLE MATERIAL ONLY

© 2007 State of New South Wales, State of Western Australia, Government of South Australia, State of Tasmania, Australian Capital Territory, Northern Territory Government, Victorian Curriculum and Assessment Authority, Queensland Studies Authority, Curriculum Corporation on behalf of MCEETYA

SAMPLE MATERIAL ONLY

1 Which of the following correctly completes the sentence?

Shade one bubble.

That car belongs to James. Give it back to ____ immediately.

- it
- him
- them
- himself

2 Which of the following correctly completes the sentence?

My father told me to ____ a new shirt for the party.

- chose
- choose
- chosen
- choosing

3 Which of the following correctly completes the sentence?

"Never mind," said Mark. "I'll do it ____ ."

- myself
- himself
- yourself
- themselves

© 2007 State of New South Wales, State of Western Australia, Government of South Australia, State of Tasmania, Australian Capital Territory, Northern Territory Government, Victorian Curriculum and Assessment Authority, Queensland Studies Authority, Curriculum Corporation on behalf of MCEETYA

SAMPLE MATERIAL ONLY

1

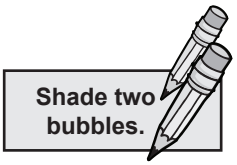

Shade **two** bubbles to show which underlined words should start with a capital letter.

Last week, my friend lauren sent me a postcard from perth.

2 Shade **two** bubbles to show where speech marks (“ ”) should go.

May I have some more toast please? asked Jessica.

3

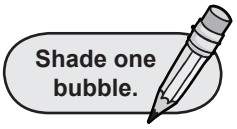

Shade one bubble to show where the missing full stop (.) should go.

It rained yesterday Today it is sunny.

© 2007 State of New South Wales, State of Western Australia, Government of South Australia, State of Tasmania, Australian Capital Territory, Northern Territory Government, Victorian Curriculum and Assessment Authority, Queensland Studies Authority, Curriculum Corporation on behalf of MCEETYA

NATIONAL ASSESSMENT PROGRAM LITERACY AND NUMERACY

NUMERACY

YEAR 3

SAMPLE QUESTIONS

These sample questions illustrate some of the question types and formats which will appear in the 2008 NAPLAN.

Curriculum Corporation gratefully acknowledges the following organisations in contributing sample material to this document:

- The New South Wales Department of Education and Training
- The Western Australian Department of Education and Training
- The South Australian Department of Education and Children's Services
- The Tasmanian Department of Education
- The Australian Capital Territory Department of Education and Training;
- The Northern Territory Department of Employment Education and Training
- The Victorian Curriculum and Assessment Authority
- The Queensland Studies Authority

© 2007 State of New South Wales through the Department of Education and Training
State of Western Australia through the Department of Education and Training
Government of South Australia through the Department of Education and Children's Services
State of Tasmania through the Department of Education
Australian Capital Territory through the Department of Education and Training
Northern Territory Government through the Department of Employment Education and Training
Victorian Curriculum and Assessment Authority
Queensland Studies Authority
Curriculum Corporation on behalf of the Ministerial Council on Education, Employment, Training and Youth Affairs (MCEETYA)

The sample material in this document is copyright the above bodies. You may use it in accordance with the Terms set out in the Copyright Notice.

SAMPLE MATERIAL ONLY

1

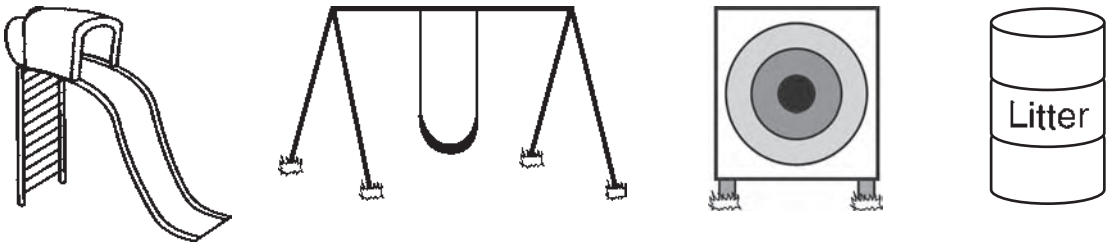

Which of these objects is shaped like a cylinder?

Shade one bubble.

2 Ali and Tony baked 25 cakes. 12 were eaten.

How many cakes were left?

Write your answer in the box.

☐ cakes

3

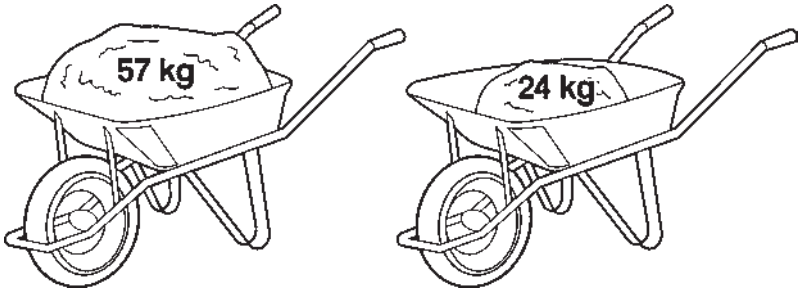

John helped Grandpa move sand.

Shade one bubble.

How much sand did they move altogether?

33 kg ○ 71 kg ○ 73 kg ○ 81 kg ○

© 2007 State of New South Wales, State of Western Australia, Government of South Australia, State of Tasmania, Australian Capital Territory, Northern Territory Government, Victorian Curriculum and Assessment Authority, Queensland Studies Authority, Curriculum Corporation on behalf of MCEETYA

SAMPLE MATERIAL ONLY

1

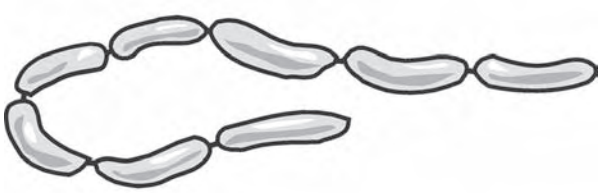

Each sausage in the string is about 10 cm long.

Shade one bubble.

The length of the sausage string is closest to

42 cm ⬭ 61 cm ⬭ 84 cm ⬭ 93 cm ⬭

2 Dog food costs $1.20 per tin. Jim spends $6.00 on dog food.

How many tins does he buy?

Write your answer in the box.

☐ tins

3

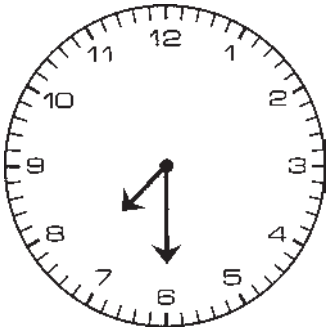

What time is shown on this clock?

Shade one bubble.

7:00 ⬭ 7:30 ⬭ 8:00 ⬭ 8:30 ⬭

© 2007 State of New South Wales, State of Western Australia, Government of South Australia, State of Tasmania, Australian Capital Territory, Northern Territory Government, Victorian Curriculum and Assessment Authority, Queensland Studies Authority, Curriculum Corporation on behalf of MCEETYA

SAMPLE MATERIAL ONLY

1

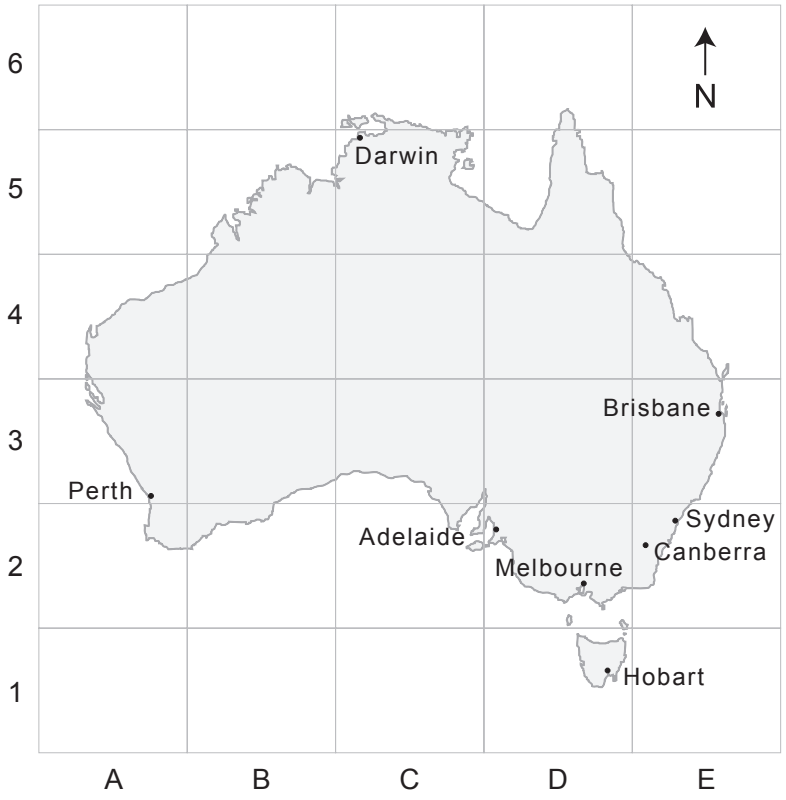

Here is a map of Australia.

Shade one bubble.

Which city is in E3?

Perth ⬭ Brisbane ⬭ Canberra ⬭ Melbourne ⬭

2 Where is Hobart on the grid?

D1 ⬭ B1 ⬭ D6 ⬭ B6 ⬭

3 Write the missing number in the box.

Write your answer in the box.

13 + 67 = 80

23 + 57 = 80

33 + ☐ = 80

© 2007 State of New South Wales, State of Western Australia, Government of South Australia, State of Tasmania, Australian Capital Territory, Northern Territory Government, Victorian Curriculum and Assessment Authority, Queensland Studies Authority, Curriculum Corporation on behalf of MCEETYA

SAMPLE MATERIAL ONLY

1 Write the missing number in this pattern.

Write your answer in the box.

16, 23, [ ], 37, 44, 51.

2

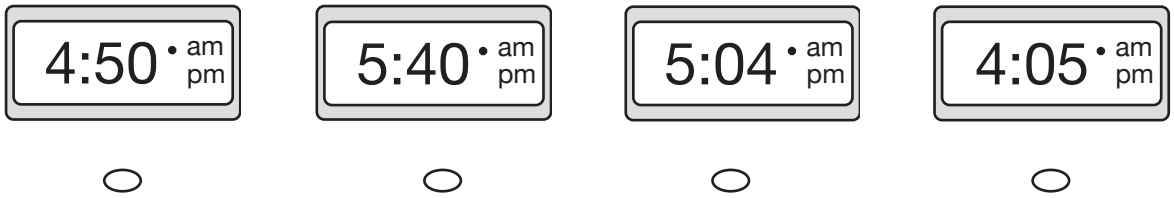

Which clock shows the time as 5 minutes past 4?

Shade one bubble.

3

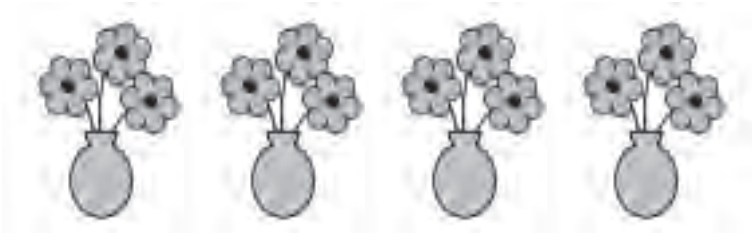

The total number of flowers is equal to

4×3 $4 + 3$ $4 \div 3$ $4 - 3$

4

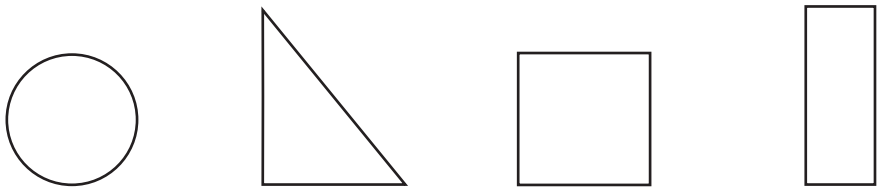

Which one of these shapes is a triangle?

© 2007 State of New South Wales, State of Western Australia, Government of South Australia, State of Tasmania, Australian Capital Territory, Northern Territory Government, Victorian Curriculum and Assessment Authority, Queensland Studies Authority, Curriculum Corporation on behalf of MCEETYA

SAMPLE MATERIAL ONLY

1 Look at this table.

Shade one bubble.

VISITORS TO THE ANIMAL PARK						
	Monday	Tuesday	Wednesday	Thursday	Friday	Saturday
Adults	40	36	24	54	29	82
Children	75	157	97	175	117	59

Which day did the **most** children visit the Animal Park?

Tuesday ⬭ Wednesday ⬭ Thursday ⬭ Friday ⬭

2

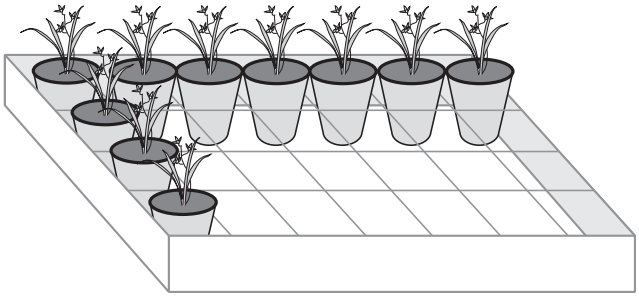

How many pots will there be when the tray is full?

10 ⬭ 11 ⬭ 18 ⬭ 28 ⬭

3

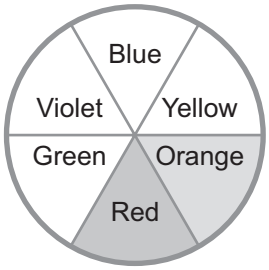

Ralph painted the shaded parts on this colour wheel.

How many parts of the wheel did he paint?

2 out of 2 parts ⬭ 2 out of 4 parts ⬭ 2 out of 6 parts ⬭ 6 out of 2 parts ⬭

© 2007 State of New South Wales, State of Western Australia, Government of South Australia, State of Tasmania, Australian Capital Territory, Northern Territory Government, Victorian Curriculum and Assessment Authority, Queensland Studies Authority, Curriculum Corporation on behalf of MCEETYA

NATIONAL ASSESSMENT PROGRAM LITERACY AND NUMERACY

READING

YEAR 3

SAMPLE QUESTIONS

These sample questions illustrate some of the question types and formats which will appear in the 2008 NAPLAN.

Curriculum Corporation gratefully acknowledges the following organisations in contributing sample material to this document:

- The New South Wales Department of Education and Training
- The Western Australian Department of Education and Training
- The South Australian Department of Education and Children's Services
- The Tasmanian Department of Education
- The Australian Capital Territory Department of Education and Training;
- The Northern Territory Department of Employment Education and Training
- The Victorian Curriculum and Assessment Authority
- The Queensland Studies Authority

© 2007 State of New South Wales through the Department of Education and Training
State of Western Australia through the Department of Education and Training
Government of South Australia through the Department of Education and Children's Services
State of Tasmania through the Department of Education
Australian Capital Territory through the Department of Education and Training
Northern Territory Government through the Department of Employment Education and Training
Victorian Curriculum and Assessment Authority
Queensland Studies Authority
Curriculum Corporation on behalf of the Ministerial Council on Education, Employment, Training and Youth Affairs (MCEETYA)

The sample material in this document is copyright the above bodies. You may use it in accordance with the Terms set out in the Copyright Notice.

'Lucy's Holiday'

Scott Park Cinema presents a new movie directed by Lars Hoylen

Starring
Daniel Toppi and Magda Lane

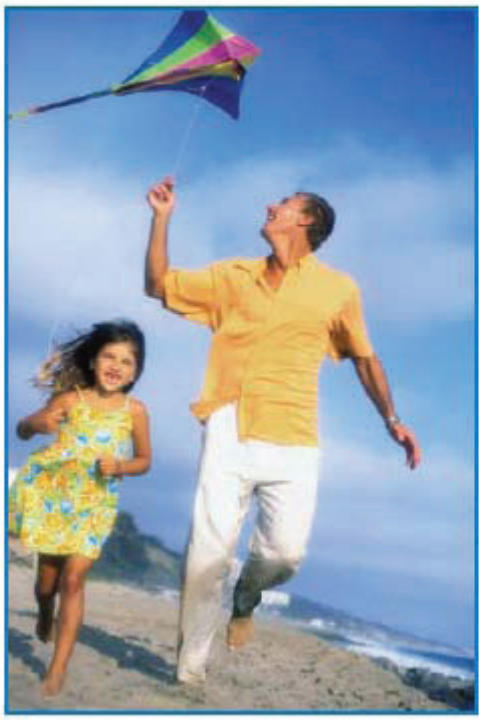

Rating: (G) – recommended for all ages

Running time: 90 minutes

Prices:
$10 adults
$5 children aged 5–15
Children under 5 free
$15 families

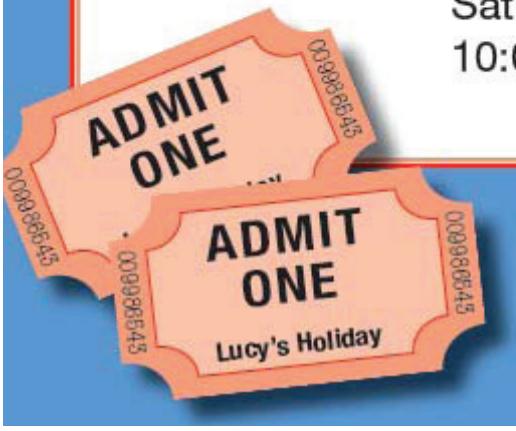

Session times: Monday to Friday
1:00 pm and 4:00 pm

Saturday and Sunday
10:00 am, 1:00 pm and 4:00 pm

© 2007 State of New South Wales, State of Western Australia, Government of South Australia, State of Tasmania, Australian Capital Territory, Northern Territory Government, Victorian Curriculum and Assessment Authority, Queensland Studies Authority, Curriculum Corporation on behalf of MCEETYA

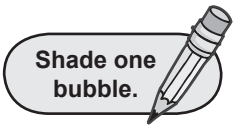

Read *Lucy's Holiday* and answer questions 1 to 5.

1 'Lucy's Holiday' was directed by

- ⬭ Scott Park.
- ⬭ Lars Hoylen.
- ⬭ Magda Lane.
- ⬭ Daniel Toppi.

2 Which section tells when 'Lucy's Holiday' will be shown?

- ⬭ Rating
- ⬭ Running time
- ⬭ Prices
- ⬭ Session times

3 The symbol (G) in the Rating section shows that 'Lucy's Holiday' is

- ⬭ a brand new movie.
- ⬭ suitable for everyone.
- ⬭ only recommended for adults.
- ⬭ being shown on the weekends.

4 How many times is 'Lucy's Holiday' being shown on Mondays?

- ⬭ once
- ⬭ twice
- ⬭ three times
- ⬭ four times

5 This passage is best described as

- ⬭ an advertisement.
- ⬭ a timetable.
- ⬭ a report.
- ⬭ a list.

SAMPLE MATERIAL ONLY

© 2007 State of New South Wales, State of Western Australia, Government of South Australia, State of Tasmania, Australian Capital Territory, Northern Territory Government, Victorian Curriculum and Assessment Authority, Queensland Studies Authority, Curriculum Corporation on behalf of MCEETYA

This is a story about a boy who delivers papers to people's houses.

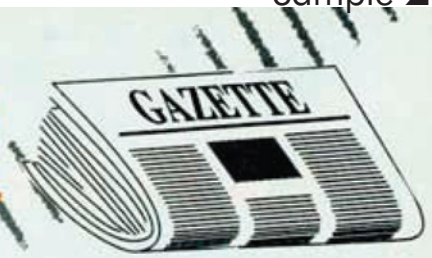

PAPERBOY

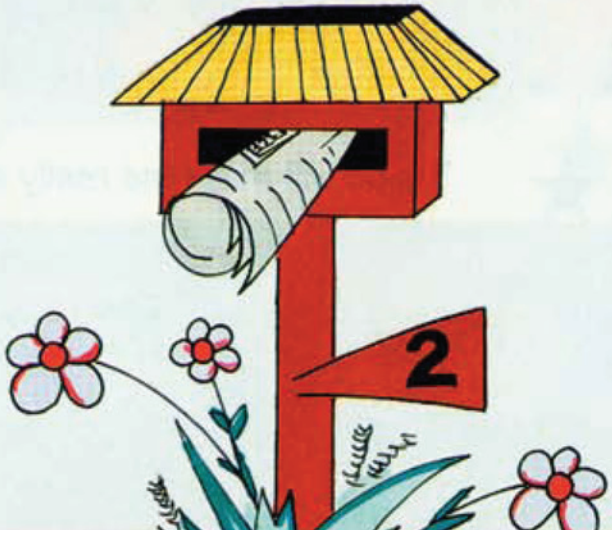

Mr Drake came out to his letter-box to get his copy of the Gazette. 'What sort of paper boy do you call yourself, eh?' he said sternly to Splinter. 'You left this paper jutting out of the back of my box. I've got a good mind to go round to the newsagency and complain.'

'Last time you told me not to leave it poking out the front because it wasn't in line with the fence,' Splinter said. 'Your box is the wrong size, Mr Drake. I've got to leave the paper sticking out one side or the other.'

'Stuff and nonsense,' said Mr Drake. 'Papers can be folded to fit any space. That's the fault of modern day children; none of you will take the time to do a good, honest job.'

The Paperboy – text: Reproduced with permission from *Junk Castle*, Robin Klein, Hachette Livre Australia, 1992.

© 2007 State of New South Wales, State of Western Australia, Government of South Australia, State of Tasmania, Australian Capital Territory, Northern Territory Government, Victorian Curriculum and Assessment Authority, Queensland Studies Authority, Curriculum Corporation on behalf of MCEETYA

Read *Paperboy* and answer questions 1 to 4.

1 What was the name of the paperboy?

Shade one bubble.

- ⬭ Drake
- ⬭ Mandy
- ⬭ Gazette
- ⬭ Splinter

2 What did Splinter think was the cause of the problem?

- ⬭ The box was the wrong size.
- ⬭ The paper stuck out one end.
- ⬭ The paper could not be folded.
- ⬭ The paper wasn't in line with the fence.

3 Mr. Drake said that the paperboy could fix the problem by

- ⬭ folding the paper.
- ⬭ letting the paper stick out.
- ⬭ stuffing the paper in any space.
- ⬭ complaining to the newsagency.

4 What did Mr. Drake say that modern day children do **not** do?

- ⬭ say 'Stuff and nonsense'
- ⬭ take time to do a good, honest job
- ⬭ leave the paper in line with the fence
- ⬭ leave the paper sticking out of the letter-box

SAMPLE MATERIAL ONLY

© 2007 State of New South Wales, State of Western Australia, Government of South Australia, State of Tasmania, Australian Capital Territory, Northern Territory Government, Victorian Curriculum and Assessment Authority, Queensland Studies Authority, Curriculum Corporation on behalf of MCEETYA

NATIONAL ASSESSMENT PROGRAM LITERACY AND NUMERACY

WRITING

YEAR 3

SAMPLE FORMAT

Curriculum Corporation gratefully acknowledges the following organisations in contributing sample material to this document:

- The New South Wales Department of Education and Training
- The Western Australian Department of Education and Training
- The South Australian Department of Education and Children's Services
- The Tasmanian Department of Education
- The Australian Capital Territory Department of Education and Training;
- The Northern Territory Department of Employment Education and Training
- The Victorian Curriculum and Assessment Authority
- The Queensland Studies Authority

© 2007 State of New South Wales through the Department of Education and Training
State of Western Australia through the Department of Education and Training
Government of South Australia through the Department of Education and Children's Services
State of Tasmania through the Department of Education
Australian Capital Territory through the Department of Education and Training
Northern Territory Government through the Department of Employment Education and Training
Victorian Curriculum and Assessment Authority
Queensland Studies Authority
Curriculum Corporation on behalf of the Ministerial Council on Education, Employment, Training and Youth Affairs (MCEETYA)

The sample material in this document is copyright the above bodies. You may use it in accordance with the Terms set out in the Copyright Notice.

DISCOVERY

Today you are going to write a narrative or story.
The idea for your story is **'DISCOVERY'**.

Some people say you learn something new every day.

We can make all sorts of discoveries. We might discover a new idea, an interesting object or a secret. We might even discover a new land or planet.

Some discoveries can help people. Others are important personal discoveries that tell us something about ourselves.

Think about:

- Who are the characters and where are they?
- What is the complication or problem to be solved?
- How will the story end?

Your story may be chosen to be published.

Remember to:

- Plan your story before you start.
- Write in sentences.
- Pay attention to the words you choose, your spelling and punctuation.
- Check and edit your writing when you have finished.

© 2007 State of New South Wales, State of Western Australia, Government of South Australia, State of Tasmania, Australian Capital Territory, Northern Territory Government, Victorian Curriculum and Assessment Authority, Queensland Studies Authority, Curriculum Corporation on behalf of MCEETYA

Compass: Sanja Gjenero / stock.xchng; Globe: Vjeran Lisjak / stock.xchng; Map: BSK / stock.xchng; Elephant: Volker Schumann / stock.xchng; Treasure chest: Ahmed Al-Shukaili / stock.xchng; Rubiks cube: Kalyana Sundaram / stock.xchng; Fingerprint:Davide Guglielmo / stock.xchng

WRITING

SAMPLE MATERIAL ONLY

© 2007 State of New South Wales, State of Western Australia, Government of South Australia, State of Tasmania, Australian Capital Territory, Northern Territory Government, Victorian Curriculum and Assessment Authority, Queensland Studies Authority, Curriculum Corporation on behalf of MCEETYA

NATIONAL ASSESMENT PROGRAM LITERACY AND NUMERACY

LANGUAGE CONVENTIONS YEAR 3

DETAILED SUGGESTED ANSWERS TO SAMPLE QUESTIONS

KILBAHA MULTIMEDIA PUBLISHING
PO BOX 2227
KEW
VICTORIA 3101
AUSTRALIA

TEL: (03) 9018 5376
FAX: (03) 9817 4334

Email: kilbaha@gmail.com

Internet: http://kilbaha.com.au

© KILBAHA PTY LTD

SAMPLE 1

Question 1 town

The "u" in this word is wrong. It should be "w".

Another word for "**town**" is "city".

Another sentence containing this word is "Twenty thousand people live in this **town**."

Question 2 green

The "a" in this word is wrong. It should be "e".

Another word like "**green**" is "aqua".

Another sentence containing this word is "Beware of the **green**-eyed monster!"

Question 3 know

The "e" in this word is wrong. It should be "w".

Another word for "**know**" is "understand".

Another sentence containing this word is "How do you **know** that it is true?"

Question 4 jumped

The "t" in this word is wrong. It should be "ed".

Another word for "**jumped**" is "bounced".

Another sentence containing this word is "Everyone **jumped** on board the train."

Question 5 plays

The "e" in this word is wrong. It should be "y".

Another group of words for "**plays**" is "performs on".

Another sentence containing this word is "Jack **plays** cricket with John in the park."

© Kilbaha Multimedia Publishing http://kilbaha.com.au
This page must be counted in surveys by Copyright Agency Limited (CAL)
http://copyright.com.au

SAMPLE 1 (continued)

Question 6 where

"whare" in this line is wrong. It should be "**where**".

A group of words that could be used in this story instead of "**where**" is "the place".

Question 7 little

"littel" in this line is wrong. It should be "**little**".

A word that could be used in this story instead of "**little**" is "small".

Question 8 wanted

"wannted" in this line is wrong. It should be "**wanted**".

A word that could be used in this story instead of "**wanted**" is "wished".

Question 9 take

"taek" in this line is wrong. It should be "**take**".

A word that could be used in this story instead of "**take**" is "bring".

© Kilbaha Multimedia Publishing http://kilbaha.com.au
This page must be counted in surveys by Copyright Agency Limited (CAL)
http://copyright.com.au

SAMPLE 2

Question 1 him

The correct sentence is:

*That car belongs to James. Give it back to **him** immediately.*

Here is a sentence using the other words in the question:

*Give **it** to **them**, otherwise he will do it **himself**.*

Question 2 choose

The correct sentence is:

*My father told me to **choose** a new shirt for the party.*

Here is a sentence using the other words in the question:

*The **chosen** few **chose** to do this and will not be **choosing** again soon.*

Question 3 myself

The correct sentence is:

*"Never mind," said Mark. "I'll do it **myself**."*

Here is a sentence using the other words in the question:

*He will do it **himself**. You must do it **yourself** and they must do it **themselves**.*

© Kilbaha Multimedia Publishing http://kilbaha.com.au
This page must be counted in surveys by Copyright Agency Limited (CAL)
http://copyright.com.au

SAMPLE 3

Question 1 Lauren , Perth

Last week, my friend **Lauren** sent me a postcard from **Perth**.

You must use capital letters for the names of people and places

Question 2 Speech marks go before May . . . and after ?

"May I have some more toast please?" asked Jessica.

The speech marks must be placed to show **exactly** what is being said.

Question 3 Full stop goes after yesterday.

It rained yesterday. Today it is sunny.

A full stop is used at the end of a statement.

End of NAPLAN
Suggested Answers to Sample Questions
Language Conventions Year 3

KILBAHA MULTIMEDIA PUBLISHING **PO BOX 2227** **KEW** **VICTORIA 3101** **AUSTRALIA**	**TEL: (03) 9018 5376** **FAX: (03) 9817 4334** **Email: kilbaha@gmail.com** **Internet: http://kilbaha.com.au**

© Kilbaha Multimedia Publishing
This page must be counted in surveys by Copyright Agency Limited (CAL)
http://copyright.com.au

NATIONAL ASSESMENT PROGRAM
LITERACY AND NUMERACY

NUMERACY
YEAR
3

DETAILED SUGGESTED ANSWERS TO SAMPLE QUESTIONS

KILBAHA MULTIMEDIA PUBLISHING
PO BOX 2227
KEW
VICTORIA 3101
AUSTRALIA

TEL: (03) 9018 5376
FAX: (03) 9817 4334

Email: kilbaha@gmail.com

Internet: http://kilbaha.com.au

© KILBAHA PTY LTD

SAMPLE 1

Question 1

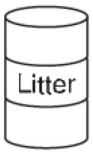

Answer is

A cylinder is three dimensional. It has a circle at each end and a curved surface.

Question 2

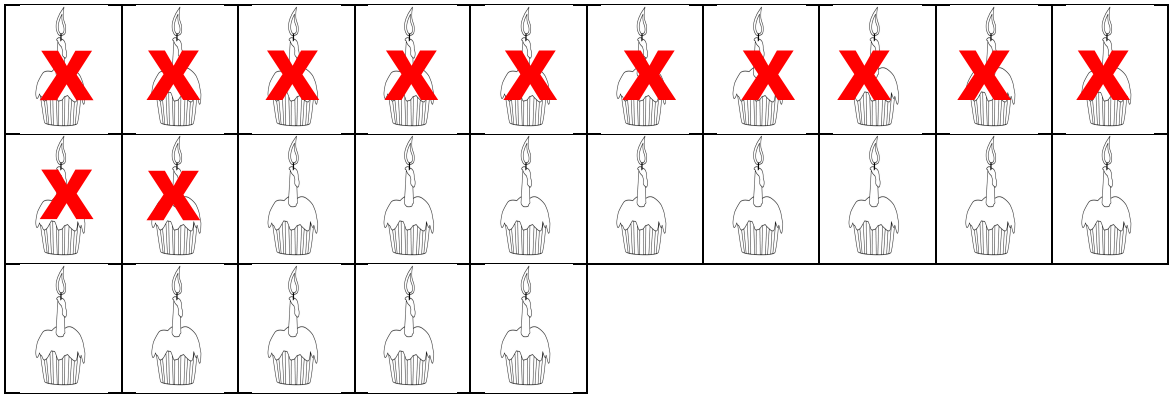

Answer = 13 cakes

25 cakes were baked and 12 were eaten.

Count the number remaining.

Question 3 Answer = 81 kg

We must **add** 57 kg and 24 kg

Here is one way to do it.

50 kg + 20 kg = 70 kg

7 kg + 4 kg = 11 kg

70 kg + 11 kg = **81 kg**

Here is another way to do it.

$$\begin{array}{r} 57 \\ +\ {}^{1}24 \\ \hline 81\text{ kg} \end{array}$$

© Kilbaha Multimedia Publishing
This page must be counted in surveys by Copyright Agency Limited (CAL)
http://copyright.com.au

SAMPLE 2

Question 1 Answer = 84 cm

There are 8 sausages and each sausage is **about** 10 cm long.

So the length of the sausage string is **close to** $8 \times 10 = 80$ cm.

There is a little bit of space between each sausage so the total length will be **a little bit more than 80 cm**.

Question 2 Answer = 5 tins

1 tin costs \$1.20
2 tins cost \$1.20 + \$1.20 = \$2.40
3 tins cost \$1.20 + \$1.20 + \$1.20 = \$3.60
4 tins cost \$1.20 + \$1.20 + \$1.20 + \$1.20 = \$4.80
5 tins cost \$1.20 + \$1.20 + \$1.20 + \$1.20 + \$1.20 = \$6.00

Question 3 Answer = 7:30

The little hand is between 7 hours and 8 hours. The time is between 7:00 and 8:00

The big hand is on the 6. This is 30 minutes.

The time is 7:30 or half past seven.

© Kilbaha Multimedia Publishing http://kilbaha.com.au
This page must be counted in surveys by Copyright Agency Limited (CAL)
http://copyright.com.au

SAMPLE 3

Question 1 Answer = Brisbane

Go up from the letter **E**.

Go across from the number **3**.

The city you find is Brisbane.

Question 2 Answer = D1

Find Hobart on the grid

Go down to find the letter **D**.

Go across to find the number **1**.

Question 3 Answer = 47

Look at the pattern

13 + 67 = 80

Add 10 to 13 to get 23. Subtract 10 from 67 to get 57

Add 10 to 23 to get 33. Subtract 10 from 57 to get 47.

OR

$$\begin{array}{r} 80 \\ -33 \\ \hline 47 \end{array}$$

© Kilbaha Multimedia Publishing http://kilbaha.com.au
This page must be counted in surveys by Copyright Agency Limited (CAL)
http://copyright.com.au

SAMPLE 4

Question 1 Answer = 30

16 + 7 = 23
23 + 7 = 30
30 + 7 = 37
37 + 7 = 44
44 + 7 = 51

Question 2 Answer = 4:05

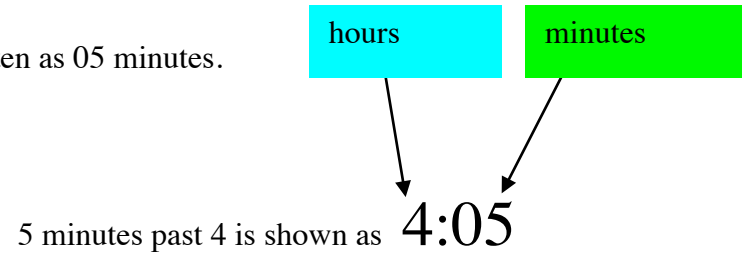

- 5 minutes past 4 means 5 minutes past 4 hours.
- In digital time, write the hours first, then a colon, **:** , then the minutes.
- 5 minutes is written as 05 minutes.

Question 3 Answer = 4 × 3

- Count the total number of flowers.
- There are four groups of 3 flowers.
- There are 12 flowers.
- 4 × 3 =12

Question 4 Answer =

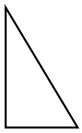

- A triangle has three sides

© Kilbaha Multimedia Publishing http://kilbaha.com.au
This page must be counted in surveys by Copyright Agency Limited (CAL)
http://copyright.com.au

SAMPLE 5

Question 1 Answer = Thursday

- On Saturday there were **59** children.
- On Monday there were **75** children.
- On Wednesday there were **97** children.
- On Friday there were **117** children.
- On Tuesday there were **157** children.
- **On Thursday there were 175 children.**

175 is the biggest number.

Question 2 Answer = 28

There are 4 rows and 7 columns. $4 \times 7 = 28$

1 row has 7 pots.
2 rows have $7 + 7 = 14$ pots.
3 rows have $7 + 7 + 7 = 21$ pots.
4 rows have $7 + 7 + 7 + 7 = 28$ pots.

Question 3 Answer = 2 out of 6 parts

On the colour wheel, there are 2 shaded parts. (Red and Orange)

Altogether, there are 6 parts on the wheel. (Red, Orange, Yellow, Blue, Violet, Green).

Ralph painted 2 out of 6 parts.

End of NAPLAN
Suggested Answers to Sample Questions
Numeracy Year 3

KILBAHA MULTIMEDIA PUBLISHING	**TEL: (03) 9018 5376**
PO BOX 2227	**FAX: (03) 9817 4334**
KEW	**Email: kilbaha@gmail.com**
VICTORIA 3101	**Internet: http://kilbaha.com.au**
AUSTRALIA	

© Kilbaha Multimedia Publishing
This page must be counted in surveys by Copyright Agency Limited (CAL)
http://copyright.com.au

NATIONAL ASSESMENT PROGRAM
LITERACY AND NUMERACY

READING
YEAR
3

DETAILED SUGGESTED ANSWERS TO SAMPLE QUESTIONS

KILBAHA MULTIMEDIA PUBLISHING
PO BOX 2227
KEW
VICTORIA 3101
AUSTRALIA

TEL: (03) 9018 5376
FAX: (03) 9817 4334

Email: kilbaha@gmail.com

Internet: http://kilbaha.com.au

© KILBAHA PTY LTD

Sample 1

Question 1 Lars Hoylen

Scott Park Cinema presents a new movie **directed** by Lars Hoylen.
The new movie is 'Lucy's Holiday'.

Question 2 Session times

The movie will be shown Monday to Friday at 1:00 pm and 4:00 pm and on Saturday and Sunday at 10:00 am, 1:00 pm and 4:00 pm. These are the session times.

Question 3 suitable for everyone

The symbol (G) is "recommended for all ages".
Another way of saying this is "suitable for everyone".

Question 4 twice

The movie will be shown Monday to Friday at 1:00 pm and 4:00 pm.
Therefore, it is shown twice on Mondays.

Question 5 an advertisement

This passage is trying to persuade people to see the new movie. It is an advertisement.

© Kilbaha Multimedia Publishing http://kilbaha.com.au
This page must be counted in surveys by Copyright Agency Limited (CAL)
http://copyright.com.au

Sample 2

Question 1 Splinter

Mr Drake spoke to a paper boy called Splinter (LINE 3)
The paper boy Splinter spoke to Mr Drake. (LINE 9)

Question 2 The box was the wrong size

Splinter says : "Your box is the wrong size Mr Drake." (LINES 9 AND 10)

Question 3 folding the paper

Mr Drake says : "Papers can be folded to fit any space." (LINES 12 AND 13)

Question 4 take time to do a good, honest job

Mr Drake says : "none of you (meaning, modern day children) will take the time to do a good, honest job." (LINES 14 AND 15)

End of NAPLAN
Suggested Answers to Sample Questions
Reading Year 3

KILBAHA MULTIMEDIA PUBLISHING **PO BOX 2227** **KEW** **VICTORIA 3101** **AUSTRALIA**	**TEL: (03) 9018 5376** **FAX: (03) 9817 4334** **Email: kilbaha@gmail.com** **Internet: http://kilbaha.com.au**

© Kilbaha Multimedia Publishing
This page must be counted in surveys by Copyright Agency Limited (CAL)
http://copyright.com.au

NATIONAL ASSESMENT PROGRAM
LITERACY AND NUMERACY

WRITING
YEAR
3
SAMPLE RESPONSE

KILBAHA MULTIMEDIA PUBLISHING
PO BOX 2227
KEW
VICTORIA 3101
AUSTRALIA

TEL: (03) 9018 5376
FAX: (03) 9817 4334

Email: kilbaha@gmail.com

Internet: http://kilbaha.com.au

© KILBAHA PTY LTD

Discovery of a Pirate Cave

Weaselpop and I were walking along the beach. The tide was in so there was only a little bit of sand. We had to walk close to the cliffs.

We saw a cave near the big rocks. Weaselpop said it was where pirates sleep. I could see a long way through the opening. I think they put their treasure under the ground. They found it on an island, put it on their ship and carried it into the cave.

I hope I can find the cave again because, if I do, I'll be rich. The pirates buried gold, necklaces and diamonds in the sand. I don't think that anyone else will find it because it is down very deep.

Next time Weaselpop and I find the cave we are going to dig up the treasure. It will be easy to move the sand because the water over it has made it soft. Then we will give it all to Granma.

End of NAPLAN
Sample Response
Writing Year 3

KILBAHA MULTIMEDIA PUBLISHING **PO BOX 2227** **KEW** **VICTORIA 3101** **AUSTRALIA**	**TEL: (03) 9018 5376** **FAX: (03) 9817 4334** **Email: kilbaha@gmail.com** **Internet: http://kilbaha.com.au**

© Kilbaha Multimedia Publishing
This page must be counted in surveys by Copyright Agency Limited (CAL)
http://copyright.com.au

NAPLAN Trial Tests Year 3

Supplied in Microsoft WORD for easy editing and Adobe PDF for easy printing.

Kilbaha Multimedia Publishing (Est. 1978) (ABN 47 065 111 373) **PO Box 2227** **Kew Vic 3101** **Australia**	**Tel: (03) 9018 5376** **Fax: (03) 9817 4334** **Email: kilbaha@gmail.com** **Web: http://kilbaha.com.au**

SCHOOL ORDER NUMBER (required) _____ **DATE** _____

NAME_____

SCHOOL _____

ADDRESS_____

CITY_____**POSTCODE**_____

TEL _____**FAX** _____

EMAIL_____

Please ✓ those required.

	Kilbaha NAPLAN Trial Tests with detailed answers and responses Year 3	Price		Kilbaha NAPLAN Trial Tests with detailed answers and responses Year 3	Price
	2015 Year 3 Language Conventions	$20		2015 Year 3 Reading	$20
	2014 Year 3 Language Conventions	$20		2014 Year 3 Reading	$20
	2013 Year 3 Language Conventions	$20		2013 Year 3 Reading	$20
	2012 Year 3 Language Conventions	$20		2012 Year 3 Reading	$20
	2011 Year 3 Language Conventions	$20		2011 Year 3 Reading	$20
	2010 Year 3 Language Conventions	$20		2010 Year 3 Reading	$20
	2009 Year 3 Language Conventions	$20		2009 Year 3 Reading	$20
	2015 Year 3 Writing	$20		2015 Year 3 Numeracy	$20
	2014 Year 3 Writing	$20		2014 Year 3 Numeracy	$20
	2013 Year 3 Writing	$20		2013 Year 3 Numeracy	$20
	2012 Year 3 Writing	$20		2012 Year 3 Numeracy	$20
	2011 Year 3 Writing	$20		2011 Year 3 Numeracy	$20
	2010 Year 3 Writing	$20		2010 Year 3 Numeracy	$20
	2009 Year 3 Writing	$20		2009 Year 3 Numeracy	$20

Please choose **one** of the following delivery methods. Cost of each delivery mode is shown.

☐ **CD-ROM by Ordinary Post = $5.00**

☐ **CD-ROM by Express Post = $10.00**

☐ **Email = $5.00**
(PDF files only and only when size permits)

☐ **Download from Web Link = $5.00**
(PDF and WORD files)

Total Amount = $_____**(All prices include GST)**

Fax to 03 9817 4334

ACARA NAPLAN TESTS
Numeracy - Detailed Answers

Supplied in Microsoft WORD for easy editing and Adobe PDF for easy printing.

Kilbaha Multimedia Publishing (Est. 1978) (ABN 47 065 111 373) **PO Box 2227** **Kew Vic 3101** **Australia**	**Tel: (03) 9018 5376** **Fax: (03) 9817 4334** **Email: kilbaha@gmail.com** **Web: http://kilbaha.com.au**

SCHOOL ORDER NUMBER (required) _____ **DATE** _____

NAME_____

SCHOOL _____

ADDRESS_____

CITY_____**POSTCODE**_____

TEL _____**FAX** _____

EMAIL_____

Please ✓ those required.

	Detailed answers to the ACARA NAPLAN Numeracy Tests *(Questions not included)*	Price		Detailed answers to the ACARA NAPLAN Numeracy Tests *(Questions not included)*	Price
	Example Test Year 3 Numeracy **	$10		Example Test Year 5 Numeracy **	$10
	2014 Year 3 Numeracy	$10		2014 Year 5 Numeracy	$10
	2013 Year 3 Numeracy	$10		2013 Year 5 Numeracy	$10
	2012 Year 3 Numeracy	$10		2012 Year 5 Numeracy	$10
	2011 Year 3 Numeracy	$10		2011 Year 5 Numeracy	$10
	2010 Year 3 Numeracy	$10		2010 Year 5 Numeracy	$10
	2009 Year 3 Numeracy	$10		2009 Year 5 Numeracy	$10
	2008 Year 3 Numeracy	$10		2008 Year 5 Numeracy	$10
	Example Test Year 7 Numeracy Non-Calculator **	$10		Example Test Year 9 Numeracy Non-Calculator **	$10
	Example Test Year 7 Numeracy Calculator **	$10		Example Test Year 9 Numeracy Calculator **	$10
	2014 Year 7 Numeracy Non-Calculator	$10		2014 Year 9 Numeracy Non-Calculator	$10
	2014 Year 7 Numeracy Calculator	$10		2014 Year 9 Numeracy Calculator	$10
	2013 Year 7 Numeracy Non-Calculator	$10		2013 Year 9 Numeracy Non-Calculator	$10
	2013 Year 7 Numeracy Calculator	$10		2013 Year 9 Numeracy Calculator	$10
	2012 Year 7 Numeracy Non-Calculator	$10		2012 Year 9 Numeracy Non-Calculator	$10
	2012 Year 7 Numeracy Calculator	$10		2012 Year 9 Numeracy Calculator	$10
	2011 Year 7 Numeracy Non-Calculator	$10		2011 Year 9 Numeracy Non-Calculator	$10
	2011 Year 7 Numeracy Calculator	$10		2011 Year 9 Numeracy Calculator	$10
	2010 Year 7 Numeracy Non-Calculator	$10		2010 Year 9 Numeracy Non-Calculator	$10
	2010 Year 7 Numeracy Calculator	$10		2010 Year 9 Numeracy Calculator	$10
	2009 Year 7 Numeracy Non-Calculator	$10		2009 Year 9 Numeracy Non-Calculator	$10
	2009 Year 7 Numeracy Calculator	$10		2009 Year 9 Numeracy Calculator	$10
	2008 Year 7 Numeracy Non-Calculator	$10		2008 Year 9 Numeracy Non-Calculator	$10
	2008 Year 7 Numeracy Calculator	$10		2008 Year 9 Numeracy Calculator	$10

** Questions included

** Questions included

Please choose **one** of the following delivery methods. Cost of each delivery mode is shown.

☐ **CD-ROM by Ordinary Post = $5.00**

☐ **CD-ROM by Express Post = $10.00**

☐ **Email = $5.00**
(PDF files only and only if size permits)

☐ **Download from Web Link = $5.00**
(PDF and WORD files)

Total Amount = $_____**(All prices include GST)**

Fax to 03 9817 4334

ACARA NAPLAN TESTS
Language Conventions - Detailed Answers

Supplied in Microsoft WORD for easy editing and Adobe PDF for easy printing.

Kilbaha Multimedia Publishing (Est. 1978) (ABN 47 065 111 373) **PO Box 2227** **Kew Vic 3101** **Australia**	**Tel: (03) 9018 5376** **Fax: (03) 9817 4334** **Email: kilbaha@gmail.com** **Web: http://kilbaha.com.au**

SCHOOL ORDER NUMBER (required) _____ **DATE** _____

NAME_____

SCHOOL _____

ADDRESS_____

CITY_____**POSTCODE**_____

TEL _____**FAX** _____

EMAIL_____

Please ✓ those required.

	Detailed answers to the ACARA NAPLAN Language Conventions Tests *(Questions not included)*	Price		Detailed answers to the ACARA NAPLAN Language Conventions Tests *(Questions not included)*	Price
	Example Test Year 3 Language **	$10		Example Test Year 5 Language **	$10
	2014 Year 3 Language Conventions	$10		2014 Year 5 Language Conventions	$10
	2013 Year 3 Language Conventions	$10		2013 Year 5 Language Conventions	$10
	2012 Year 3 Language Conventions	$10		2012 Year 5 Language Conventions	$10
	2011 Year 3 Language Conventions	$10		2011 Year 5 Language Conventions	$10
	2010 Year 3 Language Conventions	$10		2010 Year 5 Language Conventions	$10
	2009 Year 3 Language Conventions	$10		2009 Year 5 Language Conventions	$10
	2008 Year 3 Language Conventions	$10		2008 Year 5 Language Conventions	$10
	Example Test Year 7 Language **	$10		Example Test Year 9 Language **	$10
	2014 Year 7 Language Conventions	$10		2014 Year 9 Language Conventions	$10
	2013 Year 7 Language Conventions	$10		2013 Year 9 Language Conventions	$10
	2012 Year 7 Language Conventions	$10		2012 Year 9 Language Conventions	$10
	2011 Year 7 Language Conventions	$10		2011 Year 9 Language Conventions	$10
	2010 Year 7 Language Conventions	$10		2010 Year 9 Language Conventions	$10
	2009 Year 7 Language Conventions	$10		2009 Year 9 Language Conventions	$10
	2008 Year 7 Language Conventions	$10		2008 Year 9 Language Conventions	$10

** Questions included

** Questions included

Please choose **one** of the following delivery methods. Cost of each delivery mode is shown.

☐ **CD-ROM by Ordinary Post = $5.00**

☐ **CD-ROM by Express Post = $10.00**

☐ **Email = $5.00**
(PDF files only and only when size permits)

☐ **Download from Web Link = $5.00**
(PDF and WORD files)

Total Amount = $_____**(All prices include GST)**

Fax to 03 9817 4334

ACARA NAPLAN TESTS
Reading - Detailed Answers

Supplied in Microsoft WORD for easy editing and Adobe PDF for easy printing.

Kilbaha Multimedia Publishing (Est. 1978) (ABN 47 065 111 373) **PO Box 2227** **Kew Vic 3101** **Australia**	**Tel: (03) 9018 5376** **Fax: (03) 9817 4334** **Email: kilbaha@gmail.com** **Web: http://kilbaha.com.au**

SCHOOL ORDER NUMBER (required) _____ **DATE** _____

NAME_____

SCHOOL _____

ADDRESS_____

CITY_____**POSTCODE**_____

TEL _____**FAX** _____

EMAIL_____

Please ✓ those required.

	Detailed answers to the ACARA NAPLAN Reading Tests *(Questions not included)*	Price		Detailed answers to the ACARA NAPLAN Reading Tests *(Questions not included)*	Price
	Example Test Year 3 Reading **	$10		Example Test Year 5 Reading **	$10
	2014 Year 3 Reading	$10		2014 Year 5 Reading	$10
	2013 Year 3 Reading	$10		2013 Year 5 Reading	$10
	2012 Year 3 Reading	$10		2012 Year 5 Reading	$10
	2011 Year 3 Reading	$10		2011 Year 5 Reading	$10
	2010 Year 3 Reading	$10		2010 Year 5 Reading	$10
	2009 Year 3 Reading	$10		2009 Year 5 Reading	$10
	2008 Year 3 Reading	$10		2008 Year 5 Reading	$10
	Example Test Year 7 Reading **	$10		Example Test Year 9 Reading **	$10
	2014 Year 7 Reading	$10		2014 Year 9 Reading	$10
	2013 Year 7 Reading	$10		2013 Year 9 Reading	$10
	2012 Year 7 Reading	$10		2012 Year 9 Reading	$10
	2011 Year 7 Reading	$10		2011 Year 9 Reading	$10
	2010 Year 7 Reading	$10		2010 Year 9 Reading	$10
	2009 Year 7 Reading	$10		2009 Year 9 Reading	$10
	2008 Year 7 Reading	$10		2008 Year 9 Reading	$10

** Questions included

** Questions included

Please choose **one** of the following delivery methods. Cost of each delivery mode is shown.

☐ **CD-ROM by Ordinary Post = $5.00**

☐ **CD-ROM by Express Post = $10.00**

☐ **Email = $5.00**
(PDF files only and only when size permits)

☐ **Download from Web Link = $5.00**
(PDF and WORD files)

Total Amount = $_____**(All prices include GST)**

Fax to 03 9817 4334

ACARA NAPLAN TESTS
Writing - Sample Responses

Supplied in Microsoft WORD for easy editing and Adobe PDF for easy printing.

Kilbaha Multimedia Publishing (Est. 1978) (ABN 47 065 111 373) **PO Box 2227** **Kew Vic 3101** **Australia**	**Tel: (03) 9018 5376** **Fax: (03) 9817 4334** **Email: kilbaha@gmail.com** **Web: http://kilbaha.com.au**

SCHOOL ORDER NUMBER (required) _____ **DATE** _____

NAME_____

SCHOOL _____

ADDRESS_____

CITY_____**POSTCODE**_____

TEL _____**FAX** _____

EMAIL_____

Please ✓ those required.

	Sample Responses to the ACARA NAPLAN Writing Tests *(Questions not included)*	Price		Sample Responses to the ACARA NAPLAN Writing Tests *(Questions not included)*	Price
	Example Test Year 3 Writing **	$10		Example Test Year 5 Writing **	$10
	2014 Year 3 Writing P – Change a rule	$10		2014 Year 5 Writing P – Change a rule	$10
	2013 Year 3 Writing P – Hero Award	$10		2013 Year 5 Writing P – Hero Award	$10
	2012 Year 3 Writing P – Learn to cook	$10		2012 Year 5 Writing P – Learn to cook	$10
	2011 Year 3 Writing P – Toys and games	$10		2011 Year 5 Writing P – Toys and games	$10
	2010 Year 3 Writing N – What a mess!	$10		2010 Year 5 Writing N – What a mess!	$10
	2009 Year 3 Writing N – The Box	$10		2009 Year 5 Writing N – The Box	$10
	2008 Year 3 Writing N - Found	$10		2008 Year 5 Writing N - Found	$10
	Example Test Year 7 Writing **	$10		Example Test Year 9 Writing **	$10
	2014 Year 7 Writing P – Change a rule	$10		2014 Year 9 Writing P – Change a rule	$10
	2013 Year 7 Writing P – Hero Award	$10		2013 Year 9 Writing P – Hero Award	$10
	2012 Year 7 Writing P – Learn to cook	$10		2012 Year 9 Writing P – Learn to cook	$10
	2011 Year 7 Writing P – Toys and games	$10		2011 Year 9 Writing P – Toys and games	$10
	2010 Year 7 Writing N – What a mess!	$10		2010 Year 9 Writing N – What a mess!	$10
	2009 Year 7 Writing N – The Box	$10		2009 Year 9 Writing N – The Box	$10
	2008 Year 7 Writing N - Found	$10		2008 Year 9 Writing N - Found	$10

** Stimulus included – P – It is cruel to keep animals in cages.

Please choose **one** of the following delivery methods. Cost of each delivery mode is shown.

☐ **CD-ROM by Ordinary Post = $5.00**

☐ **CD-ROM by Express Post = $10.00**

☐ **Email = $5.00**
(PDF files only and only when size permits)

☐ **Download from Web Link = $5.00**
(PDF and WORD files)

Total Amount = $_____**(All prices include GST)**

Fax to 03 9817 4334

AUTHORITY TO CHARGE
STRICTLY CONFIDENTIAL

Kilbaha Multimedia Publishing (Est 1978) **(ABN 47 065 111 373)** **PO Box 2227** **Kew Vic 3101** **Australia**	**Tel: (03) 9018 5376** **Fax: (03) 9817 4334** **Email: kilbaha@gmail.com** **Web: http://kilbaha.com.au**

NAME_____

ADDRESS_____

TOWN_____

POSTCODE_____**TEL** _____**FAX** _____

EMAIL_____

I hereby authorise Kilbaha Multimedia Publishing to debit the following credit card for charges relating to the attached order or the order requested by any other means.

CARD TYPE: ☐ Mastercard
(Please Tick) ☐ Visa

3 digit security code on card

= _____

CARD NO: _____ _____ _____ _____ **EXP:** _____ / _____

CARD HOLDER NAME _____
AS SHOWN ON CARD

CARD HOLDER SIGNATURE _____

AMOUNT AUD **AUD$**_____

- Please return this form via fax to Kilbaha Multimedia Publishing on **03 9817 4334**
- You can also email this form
- You can also mail this form to **PO Box 2227 Kew Vic 3101 Australia**

Best wishes

Bill Healy
Kilbaha Multimedia Publishing